11th February

$$19 - 2 \times 8$$

$$1\frac{1}{2} \times 68$$

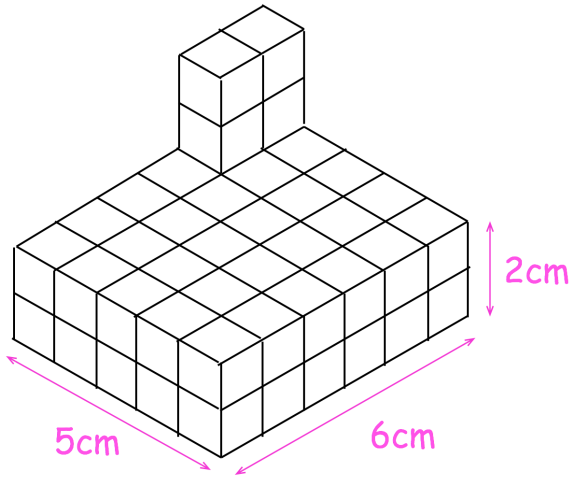

This shape is made from centimetre cubes.

How many more centimetre cubes are needed to make it into a solid cuboid 5cm wide, 6cm long and 5cm tall?

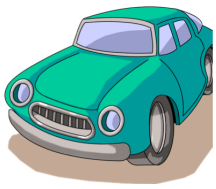

A car travels at 60 miles per hour for 3 hours.

How far does the car travel?

© Corbettmaths 2017